NAME	

PART ONE
2 MINUTES FOR THIS PAGE

1	6 and 10 is ☐	11	20 more than 17 = ☐
2	4 + 10 = ☐	12	10 ☐ / 58
3	9 ☐ / 19	13	-10 -10 ☐ ☐ 54
4	10 less than 21 is ☐	14	16 = 46 - ☐
5	☐ + 10 = 24	15	79 – 40 = ☐
6	31 – 10 = ☐		
7	3 is ☐ less than 13		
8	+10 7 ☐		
9	8 and ☐ makes 18		
10	☐ - 10 = 36		

Total out of 15:	

PART TWO
1 MINUTE FOR THIS PAGE

1 16 and 11 is ☐

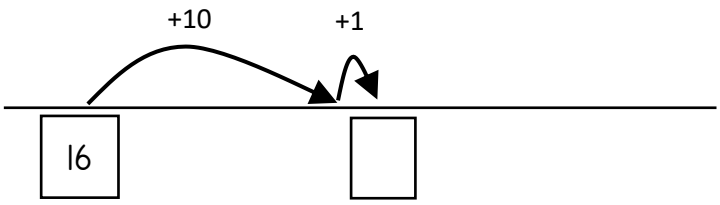

2

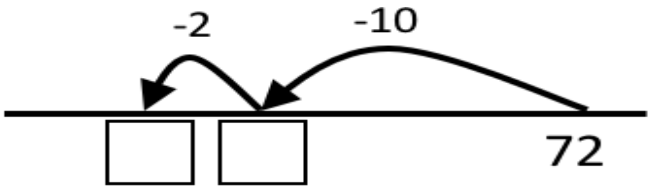

3

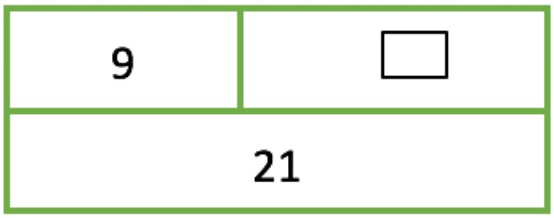

4 41 – 12 = ☐ _____

5 53 + 26 = 53 + ☐ + 6

Total out of 5:	